Name

# Probability Union, Intersection, Complement - Coins Example Problem to Venn Diagram

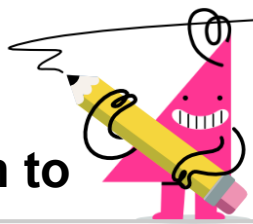

**1**

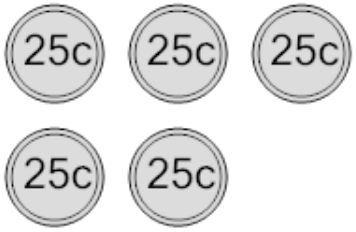


Which Venn diagram represents the probability of getting exactly 2 heads when flipping 5 coins, given that the first flip was heads?

A

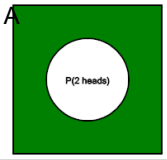


B

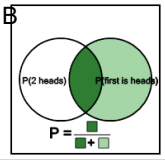


**2**

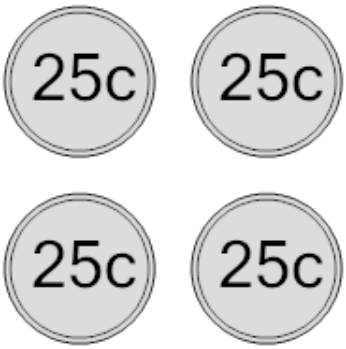


Which Venn diagram represents the probability of getting exactly 2 tails when flipping 4 coins, given that the first flip was tails?

A

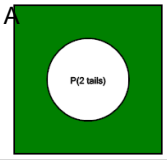


B

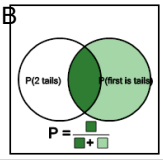


**3**

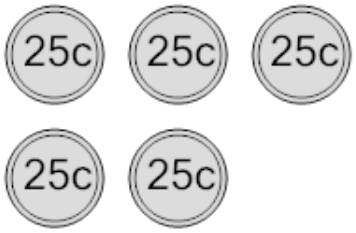


Which Venn diagram represents the probability of getting exactly 4 heads when flipping 5 coins, given that the first flip was heads?

A

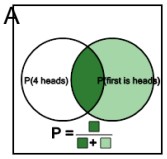


B

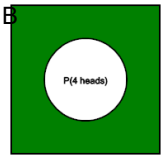


**4**

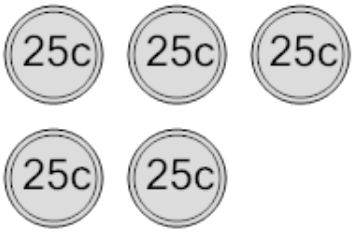


Which Venn diagram represents the probability of getting exactly 2 tails when flipping 5 coins, given that the first flip was tails?

A

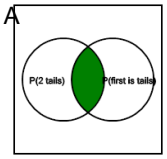


B

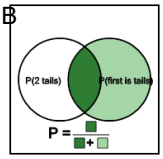


**5**

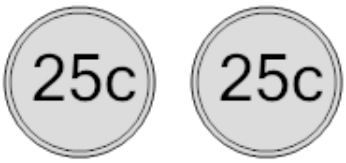


Which Venn diagram represents the probability of flipping heads at least once given two tries?

A

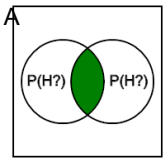


B

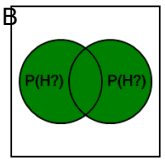


**6**

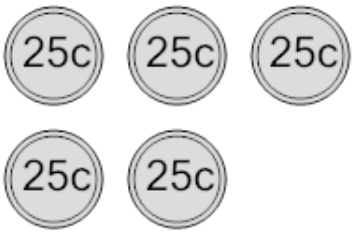


Which Venn diagram represents the probability of getting exactly 3 heads when flipping 5 coins, given that the first flip was heads?

A

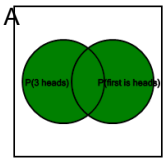


B

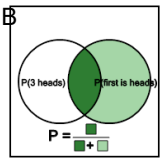


**7**

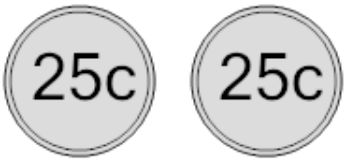


Which Venn diagram represents the probability of flipping at least one tails in 2 tries?

A

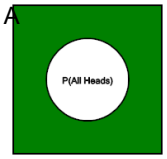


B

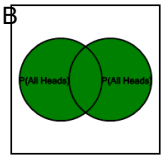


**8**

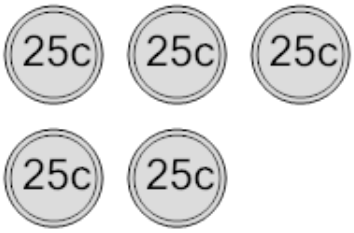


Which Venn diagram represents the probability of getting exactly 4 tails when flipping 5 coins, given that the first flip was tails?

A

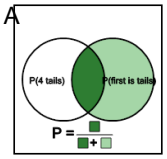


B

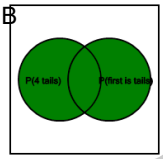